Square and Cube Numbers

Maths Mastery

Ring the square numbers.

1 49 4 17 36 89 144

75 101 81 123 46 9

100 25 66 16 121 12 64

Ring the cube numbers.

1 12 343 8 1000 125

89 64 50 81 27 1200 9

729 42 216 100 512

Match the squared and cube numbers.

2^2	49	1^3
6^2	25	
3^2	121	4^3
7^2	216	
11^2	144	6^3
9^2	16	
12^2	64	3^3
1^2	125	
4^2	1	2^3
5^2	81	
8^2	9	5^3
	27	
	36	
	8	
	4	

Square and Cube Numbers

Maths Mastery

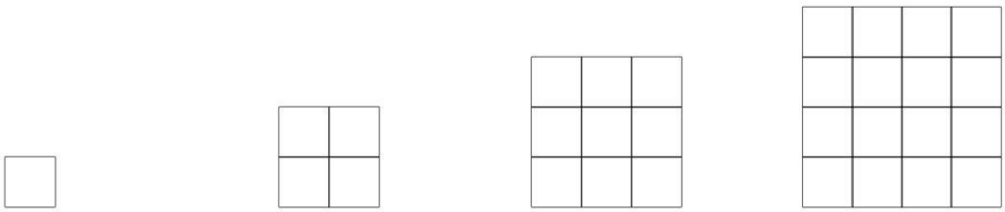

Write the number that is squared and the square number for each of these diagrams.

Number Squared: _____ _____ _____ _____

Square Number: _____ _____ _____ _____

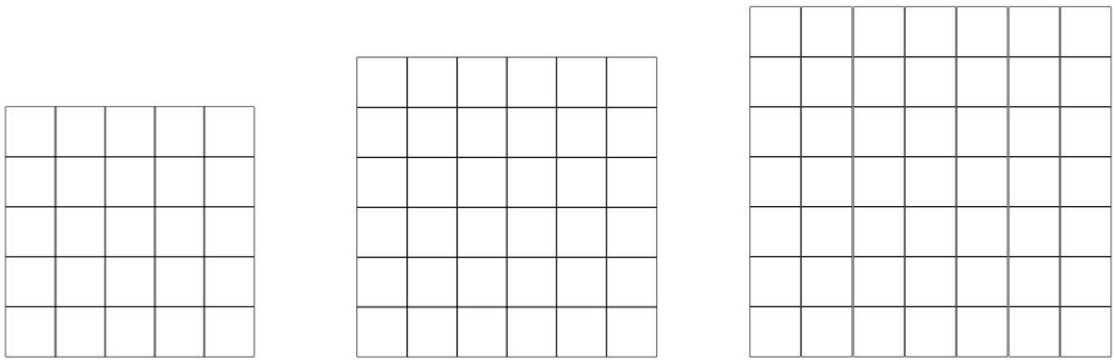

Number Squared: _____ _____ _____

Square Number: _____ _____ _____

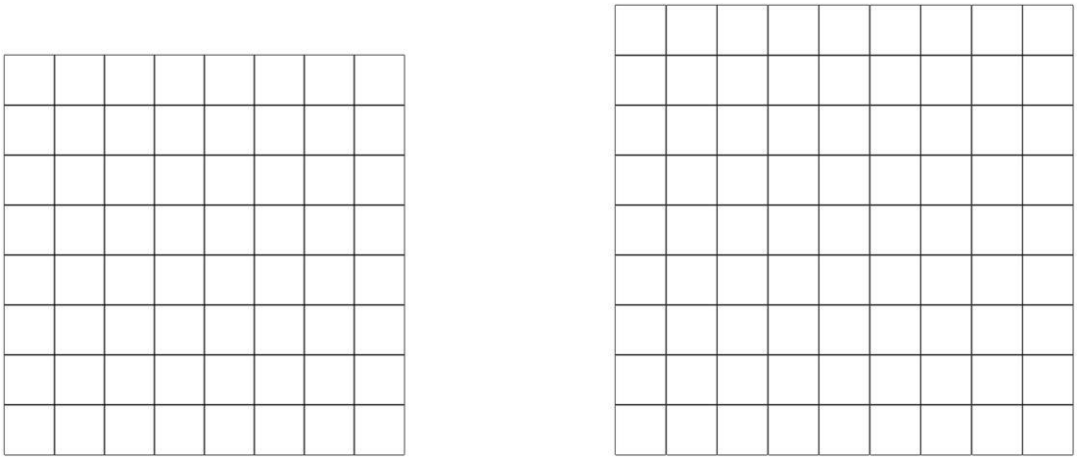

Number Squared: _____ _____

Square Number: _____ _____

Square and Cube Numbers

Maths Mastery

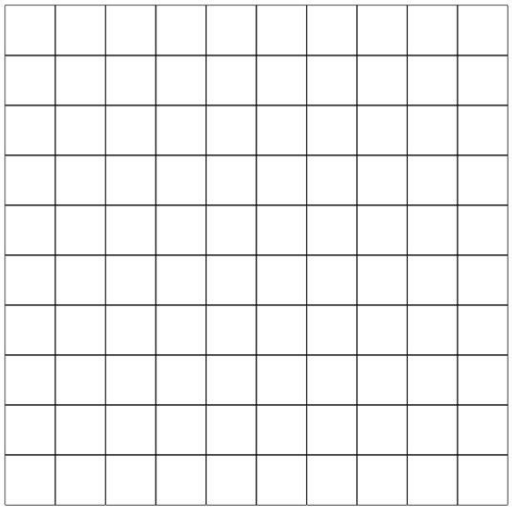

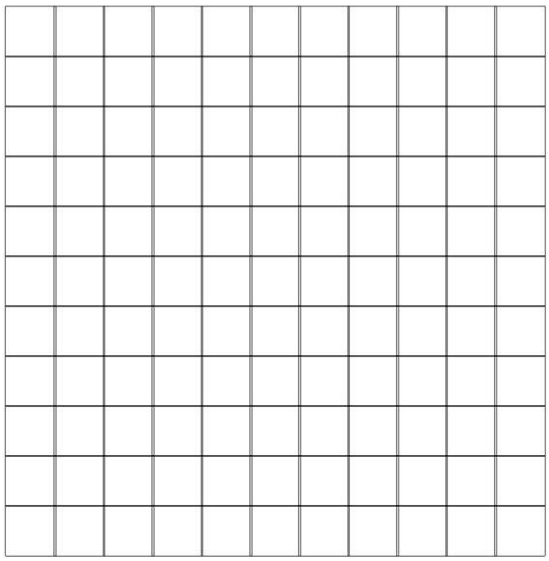

Write the number that is squared and the square number for each of these diagrams.

Number Squared: _____

Square Number: _____

Number Squared: _____

Square Number: _____

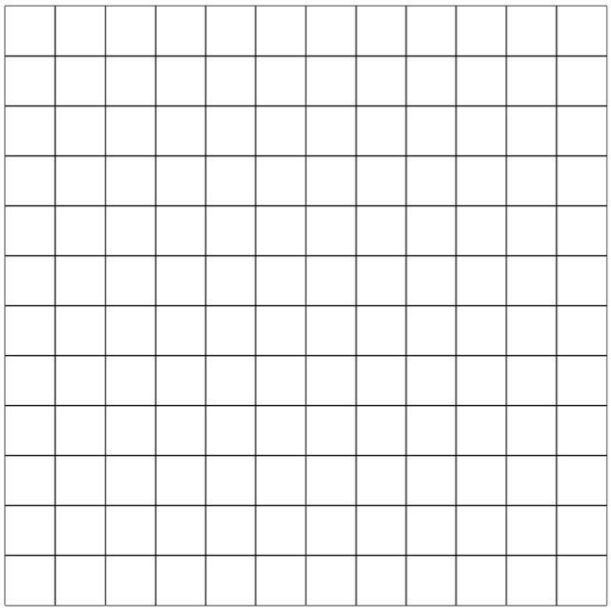

Number Squared: _____

Square Number: _____

Square and Cube Numbers

Maths Mastery

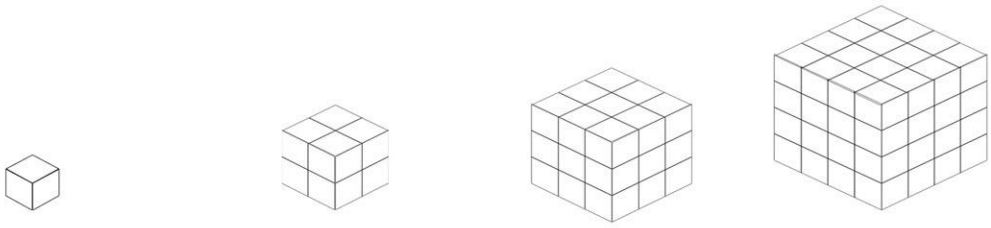

Write the number that is cubed and the cube number for each of these diagrams.

Number Cubed: _____ _____ _____ _____

Cube Number: _____ _____ _____ _____

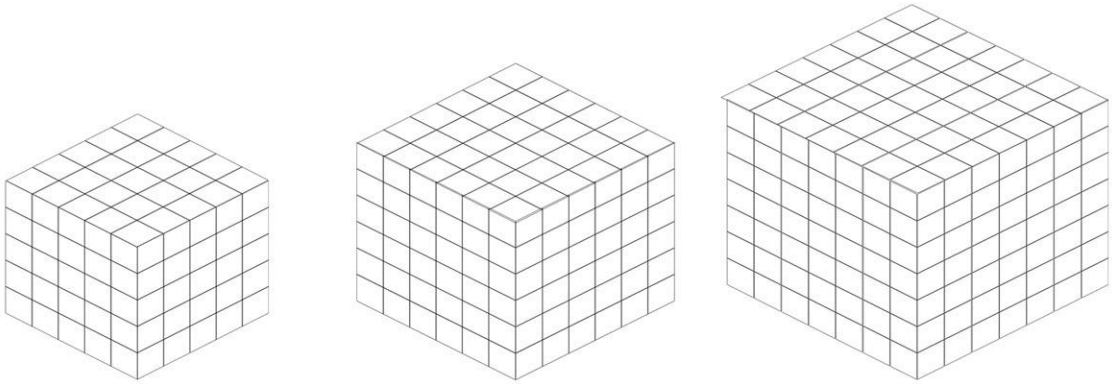

Number Cubed: _____ _____ _____

Cube Number: _____ _____ _____

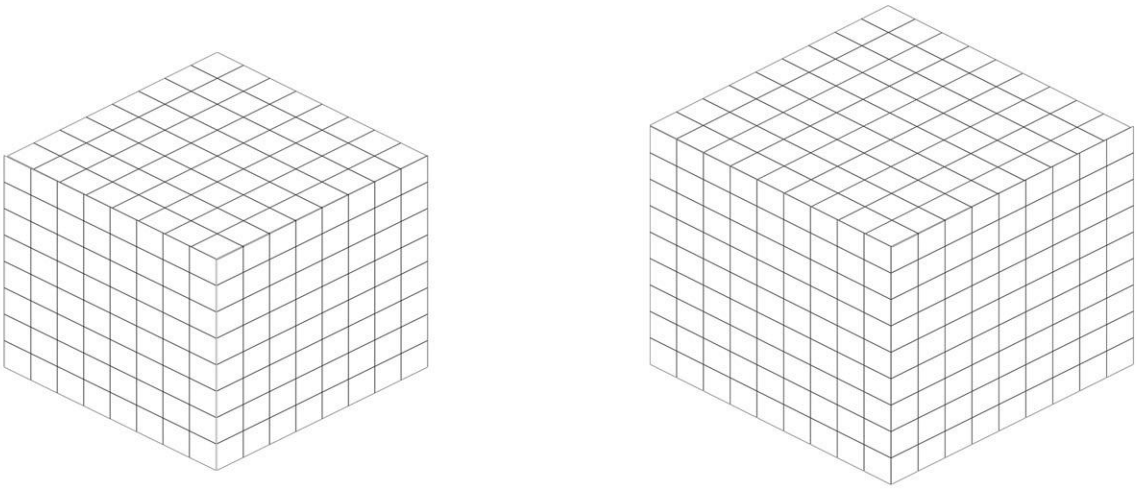

Number Cubed: _____ _____

Cube Number: _____ _____

Square and Cube Numbers Answers

Maths Mastery

Ring the square numbers.

1 49 4 17 36 89 144
75 101 81 123 9
46 121 64
100 25 66 16 12

Ring the cube numbers.

1 12 343 8 1000 125
89 81
64 50 27 1200 9
729 42 216 100 512

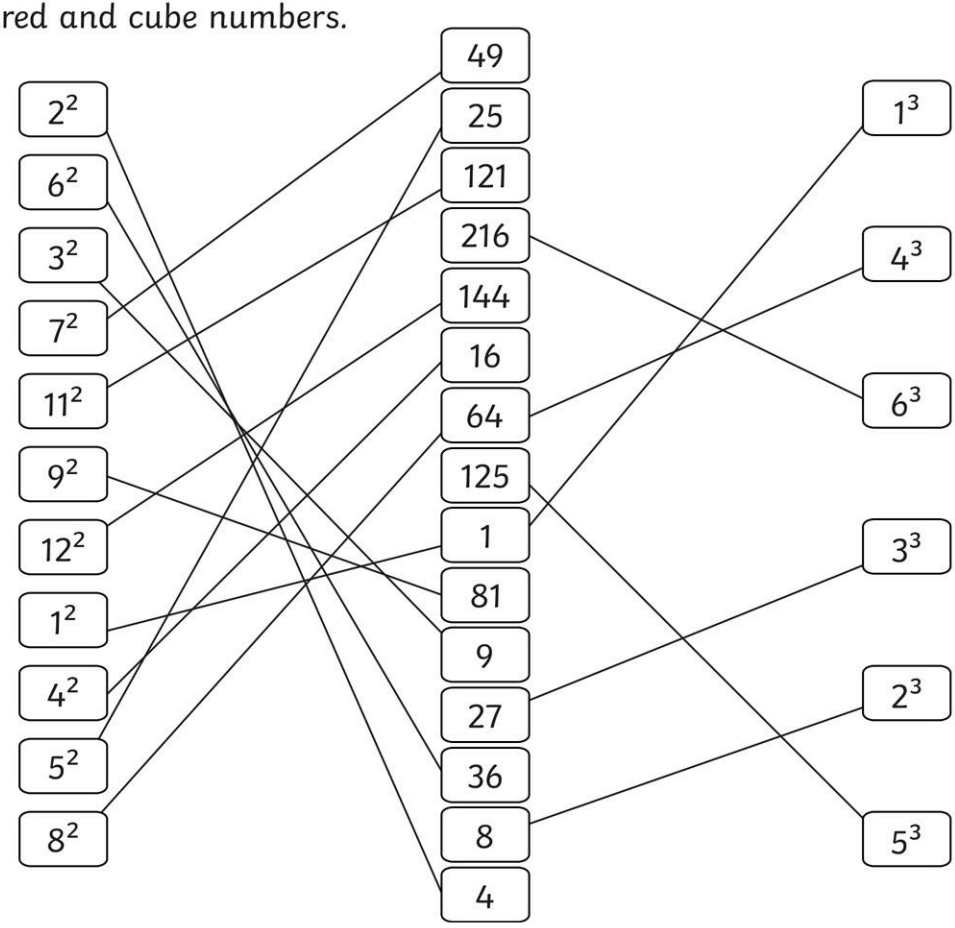

Match the squared and cube numbers.

Square and Cube Numbers Answers

Maths Mastery

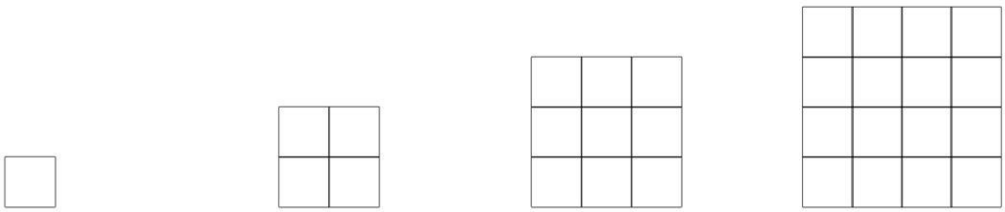

Write the number that is squared and the square number for each of these diagrams.

Number Squared:	1	2	3	4
Square Number:	1	4	9	16

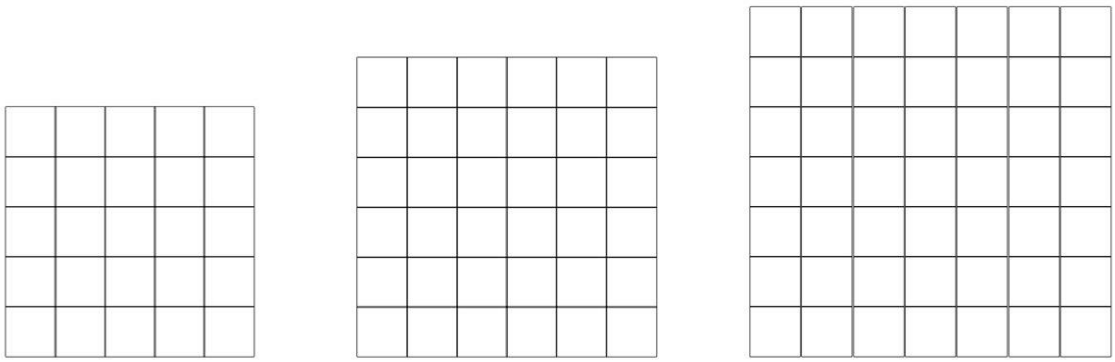

Number Squared:	5	6	7
Square Number:	25	36	49

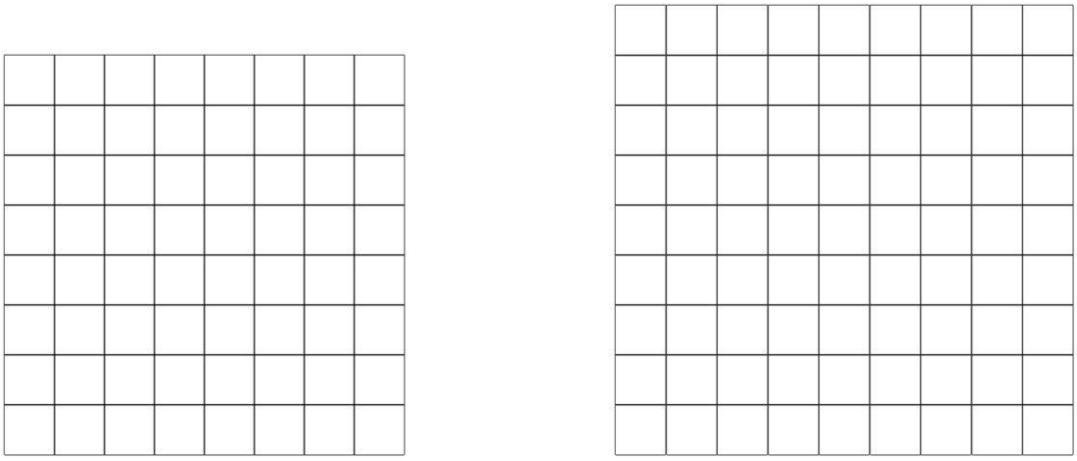

Number Squared:	8	9
Square Number:	64	81

Square and Cube Numbers Answers

Maths Mastery

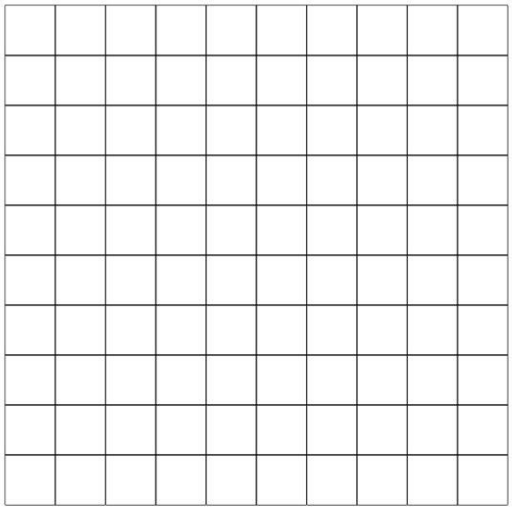

Write the number that is squared and the square number for each of these diagrams.

Number Squared: 10

Square Number: 100

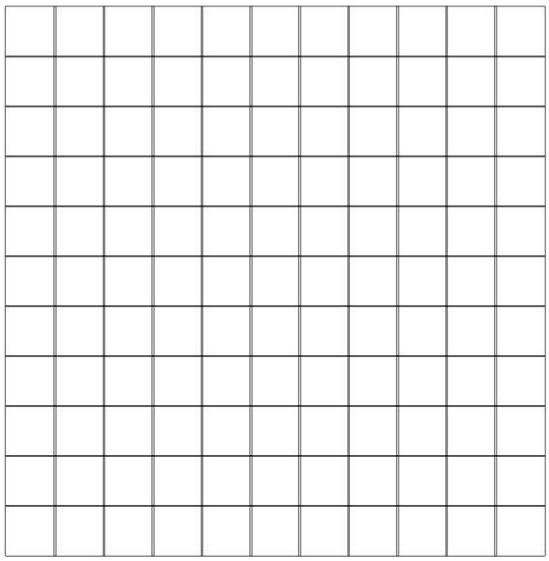

Number Squared: 11

Square Number: 121

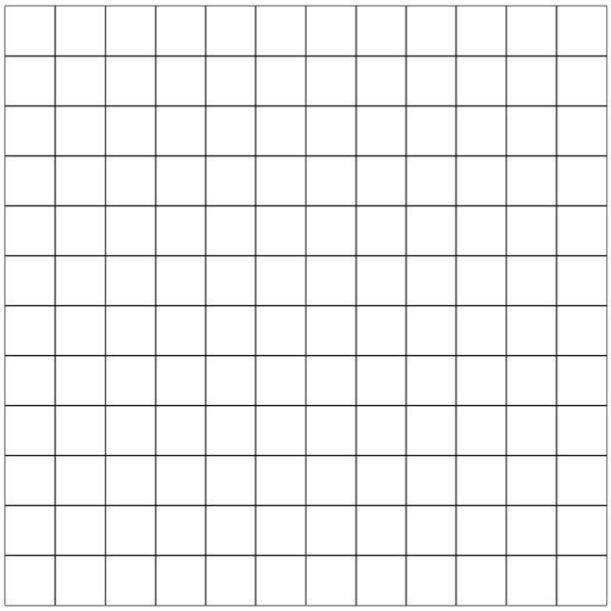

Number Squared: 12

Square Number: 144

Square and Cube Numbers Answers

Maths Mastery

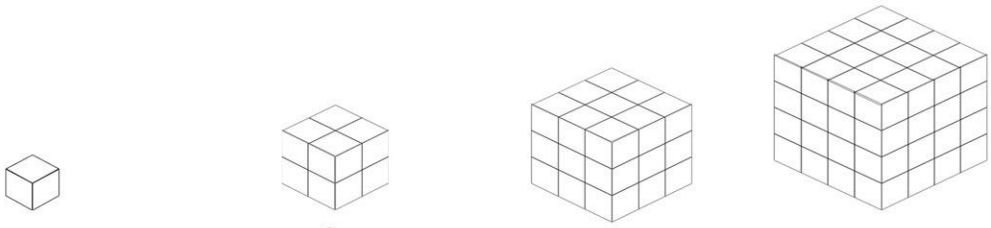

Write the number that is cubed and the cube number for each of these diagrams.

Number Cubed:	1	2	3	4
Cube Number:	1	8	27	64

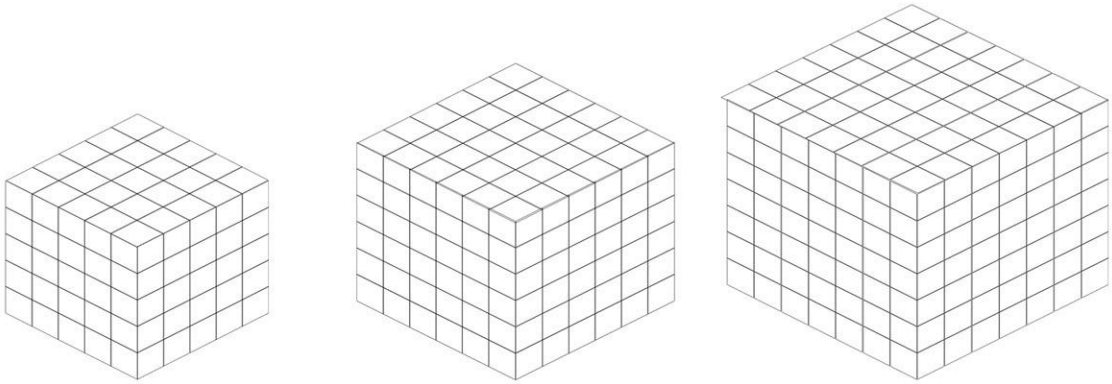

Number Cubed:	5	6	7
Cube Number:	125	216	343

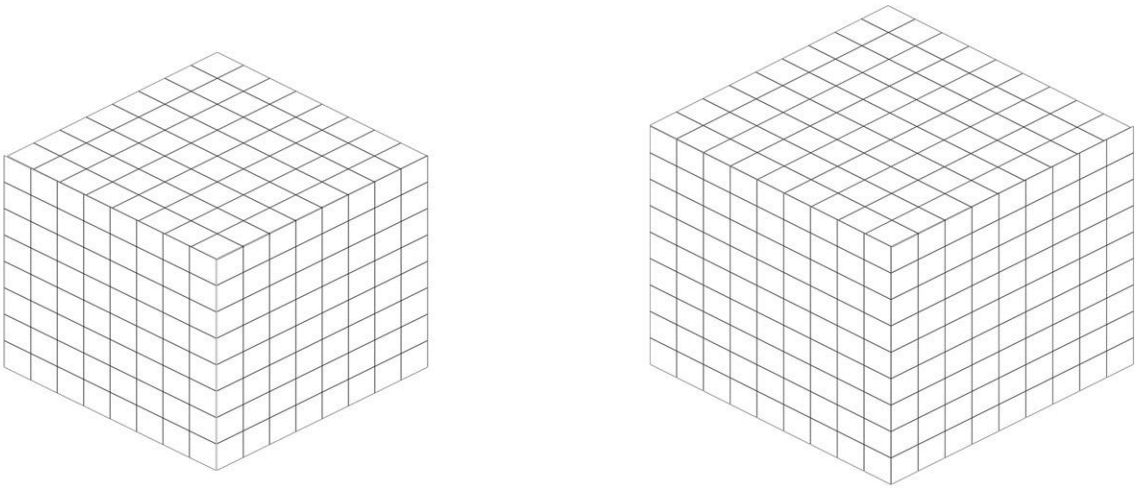

Number Cubed:	8	9
Cube Number:	512	729